Chapter 2

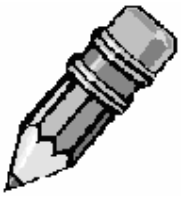

Angles Around Us

1.

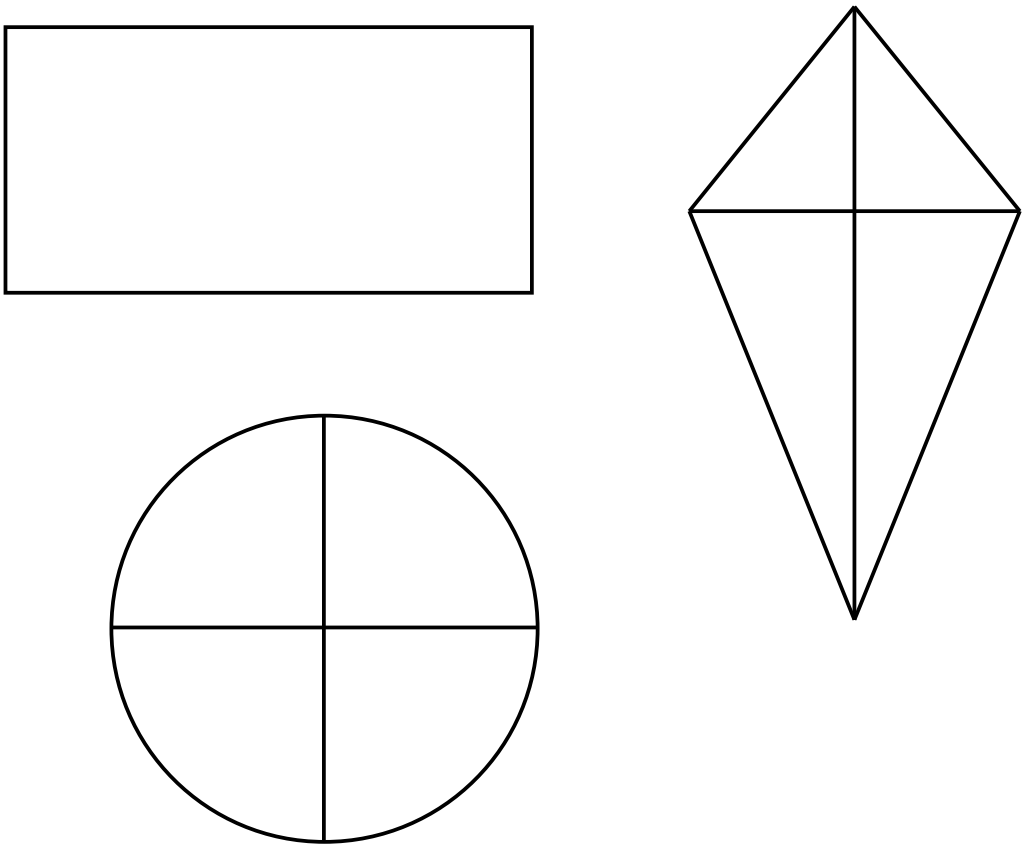

Mark all the right angles in the diagrams below with a box:

(6)

2. Say whether each angle is acute, obtuse, right or straight.

Write your answer next to each angle.

a)

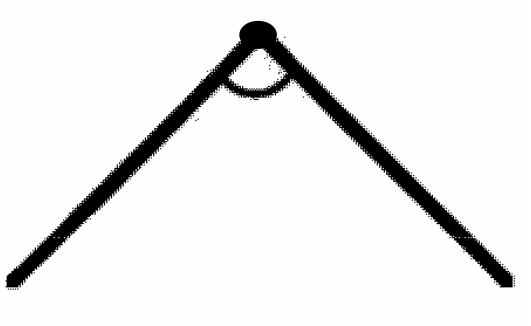

.....

b)

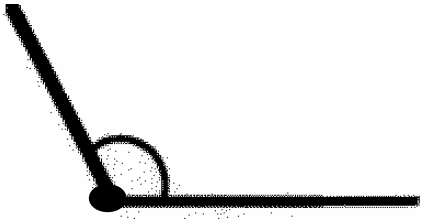

.....

c)

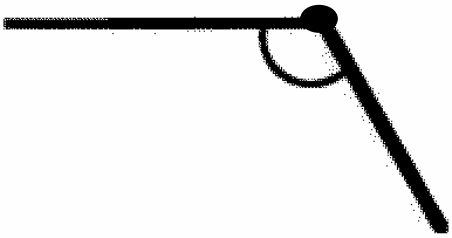

.....

d)

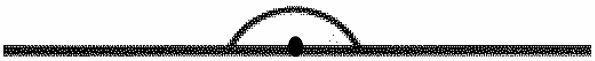

.....

e)

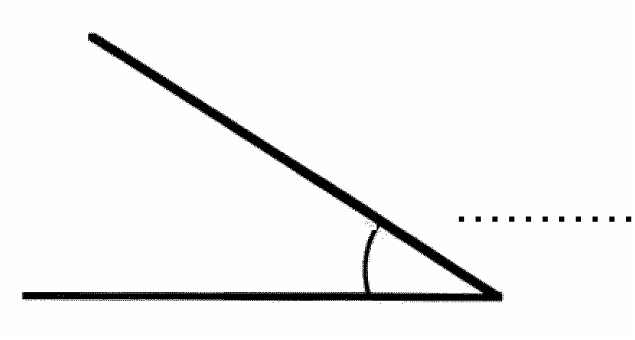

.....

f)

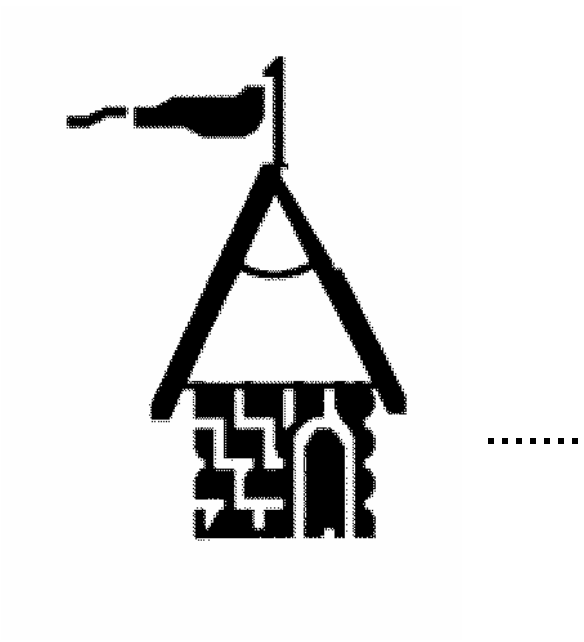

.....

g)

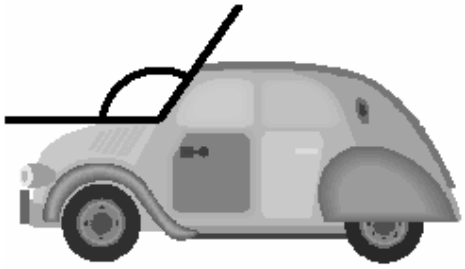

.....

(7)

3. Use the words below to complete these sentences.

right, straight line, complete turn, obtuse, acute, smaller, bigger

a) Ninety degrees make a _____ angle.

b) A _____ _____ makes 180º.

c) There are 360º in a _____ _____.

d) An acute angle is _____ than a right angle.

e) An _____ angle is bigger than a right angle.

(5)

4.

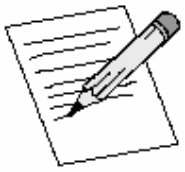

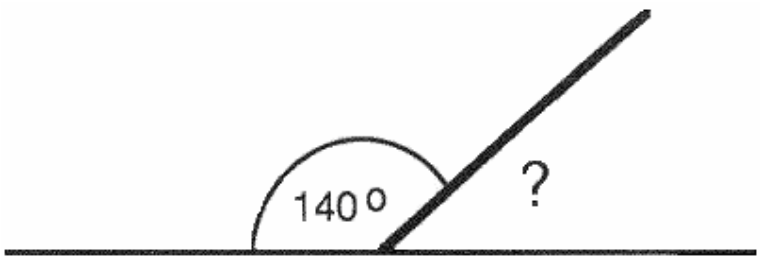

How many degrees are there in the missing angle?

(3)

5.

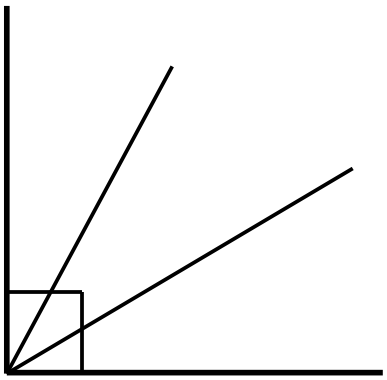

This right angle has been divided into three equal angles.

What size is each angle?

(3)

6.

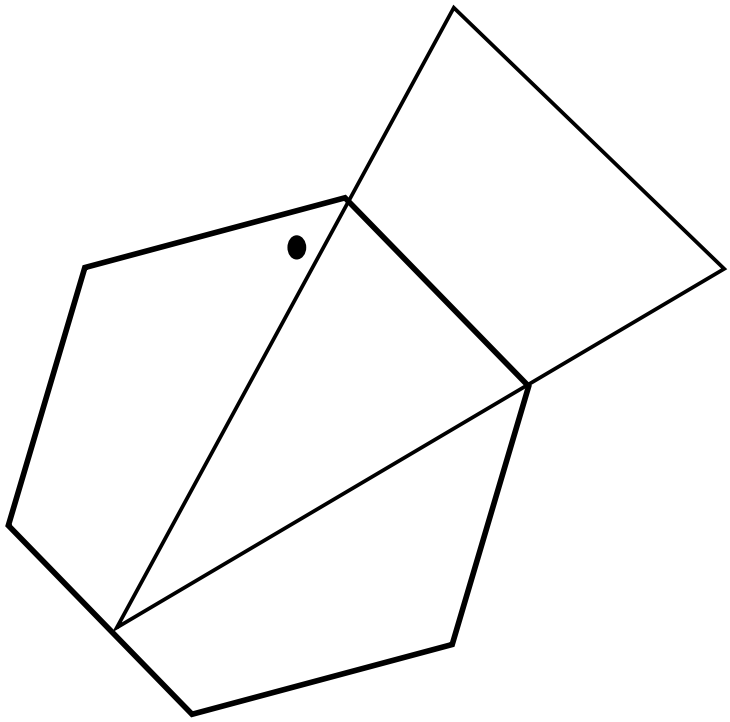

Challenge

Find 8 more acute angles.

Mark each one with a dot.

It has been started for you.

Total Found:

(6)

END OF HOMEWORK EXERCISE

[30]