Angles Around Us

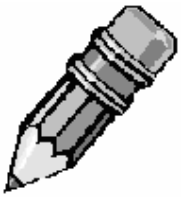

You will need a protractor 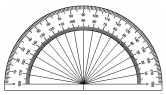

1. Measure these angles with a protractor.

a)

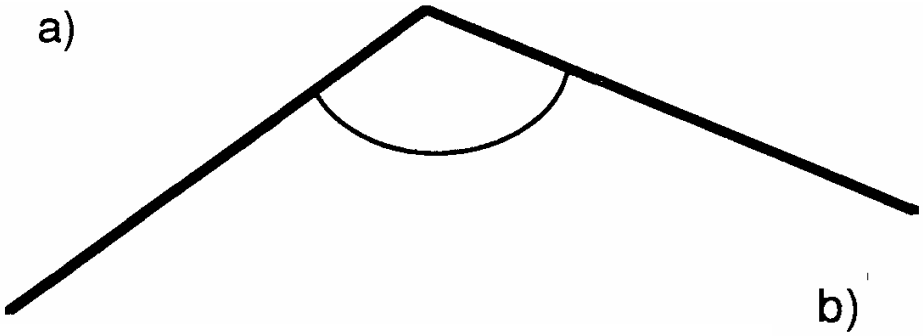

b)

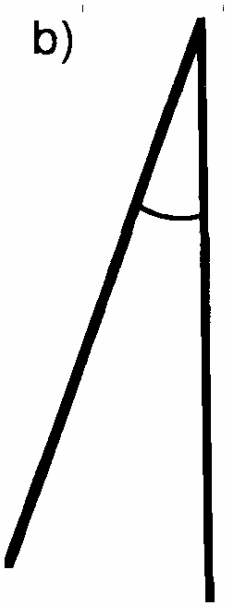

c)

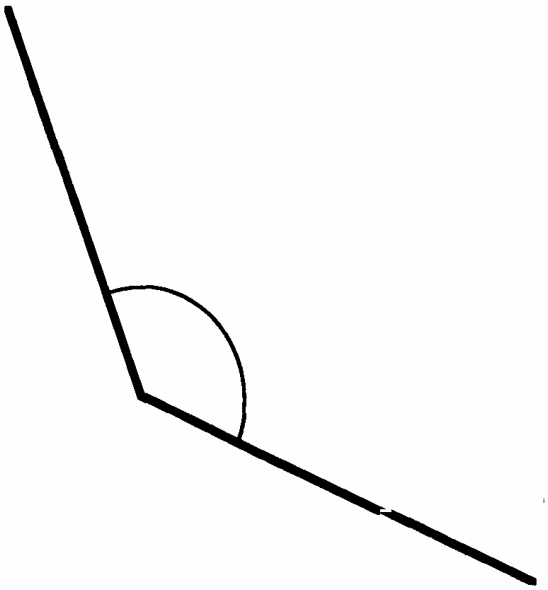

(3)

2.

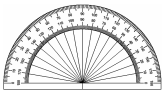

Use a protractor to draw the following angles:

a) $\angle XYZ = 75^{\circ}$

b) $\angle TSR = 120^{\circ}$

c) $\angle FED = 165^{\circ}$

(6)

3. Name the marked angle.

a)

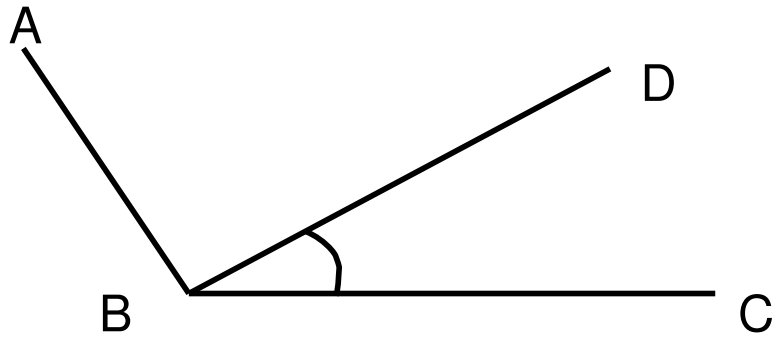

b)

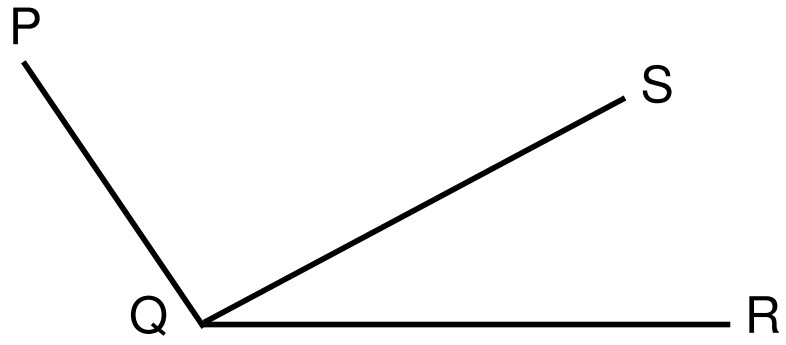

Name two angles in this drawing which have QR as an arm:

(3)

4. How many degrees are there:

a) in a right angle .....

b) in a straight line; .....

c) in a complete turn? .....

(3)

5. What **type** of angles are shown below:

a)

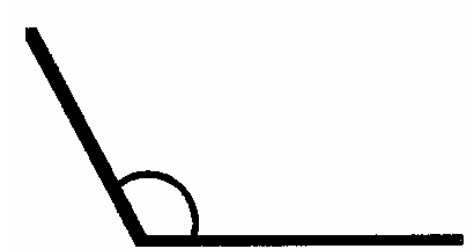

.....

b)

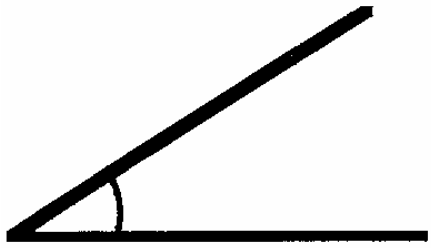

.....

c)

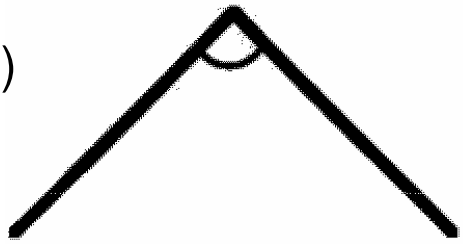

.....

d)

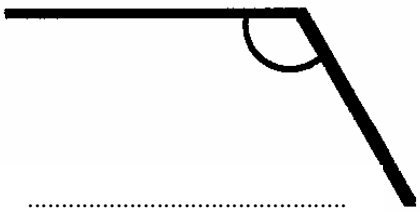

.....

e)

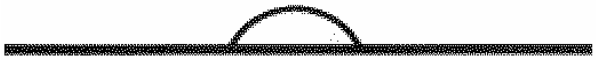

.....

f)

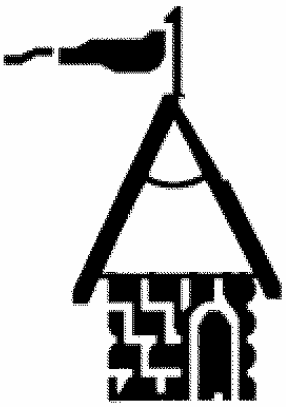

.....

g)

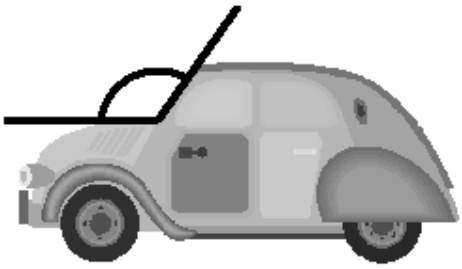

.....

(7)

6.

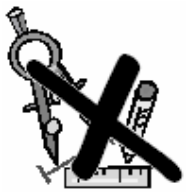

Name and **calculate** the sizes of the angles marked with arcs.

∠ ..... = ... º

a)

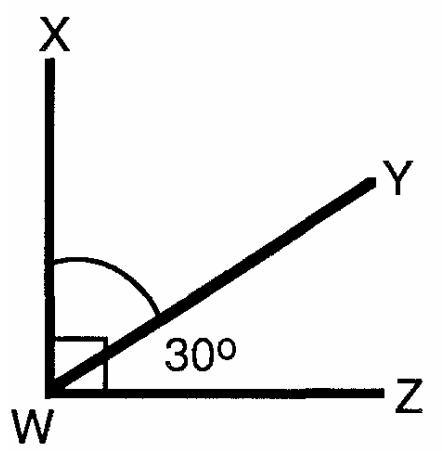

b)

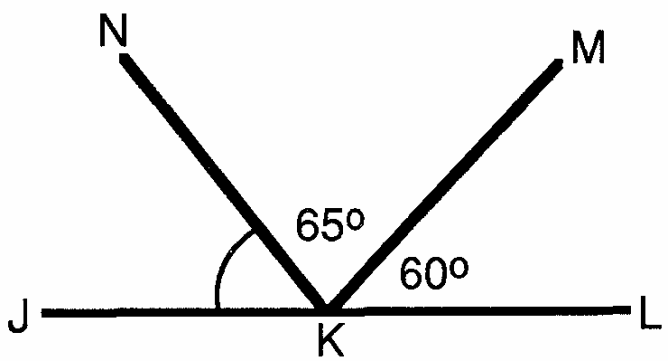

∠ ..... = ... º

c)

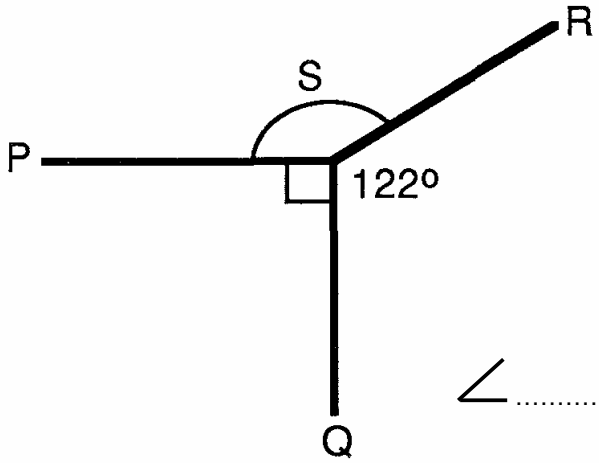

∠ ..... = ... º

(9)